math Antics® Worksheets

Name:

Date:

Measuring Angles

AAD 1

Instructions: Use a protractor to measure how many degrees each angle is.
If you don't have a protractor, then just estimate and see how close you got.

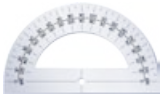

1

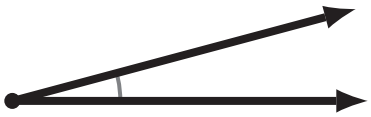

15°

2

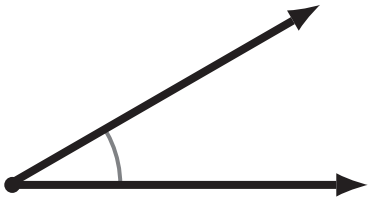

3

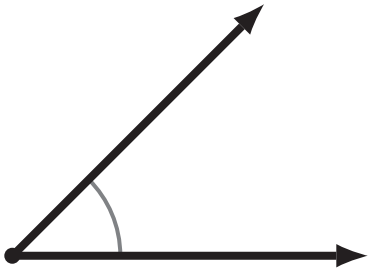

4

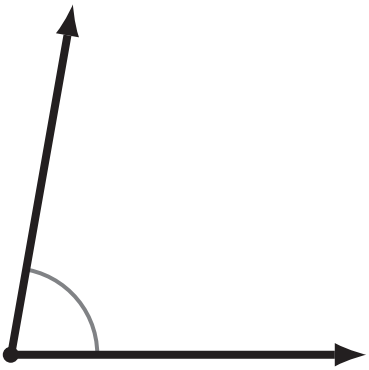

5

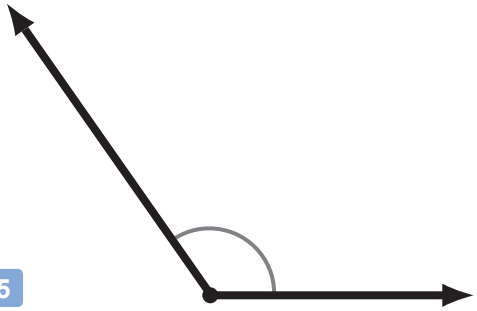

6

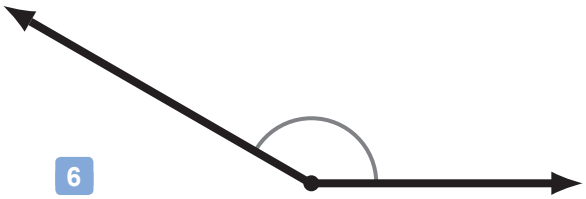

© 2013 Math Plus Motion, LLC

math Antics Worksheets

Name:

Date:

Comparing Angles

AAD 2

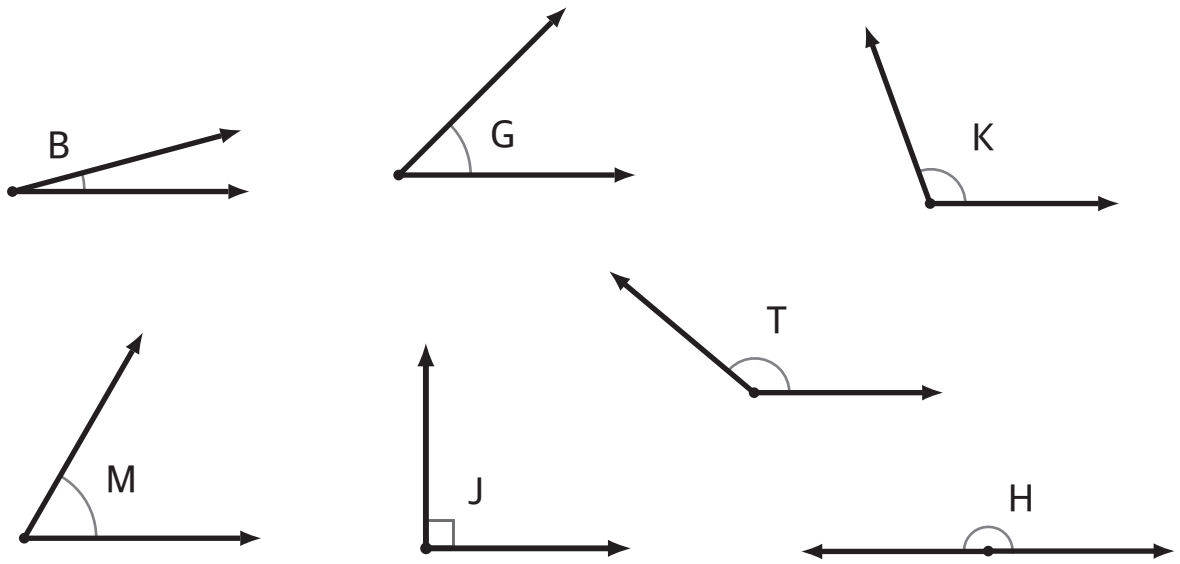

Instructions: Use the greater-than '>' and less-than '<' signs to compare these angles. (If you have trouble comparing the angles visually, you can use a protractor to measure them.)

1. ∠B < ∠G
2. ∠J ◯ ∠G
3. ∠M ◯ ∠B
4. ∠T ◯ ∠H
5. ∠J ◯ ∠K
6. ∠J ◯ ∠H
7. ∠T ◯ ∠M
8. ∠K ◯ ∠G
9. ∠G ◯ ∠M
10. ∠T ◯ ∠K

© 2013 Math Plus Motion, LLC

math Antics Worksheets

Name:

Date:

Finding an Unknown Angle

AAD 3

Instructions: For each set of complementary or supplementary angles, find the unknown angle (X).

1

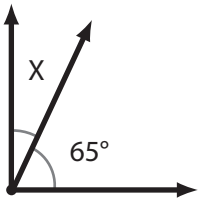

m∠X = 25°

$$\begin{array}{r} 8\,1 \\ \cancel{9}\,\cancel{0} \\ -\ 65 \\ \hline 25 \end{array}$$

2

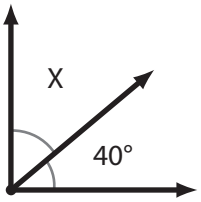

m∠X = _____

3

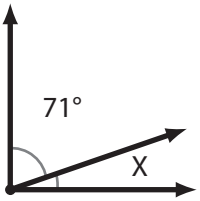

m∠X = _____

4

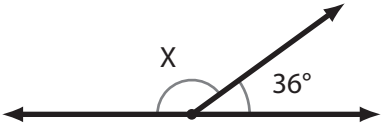

m∠X = _____

5

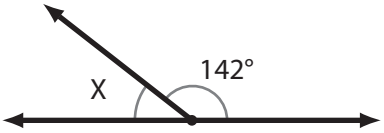

m∠X = _____

6

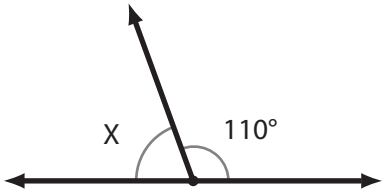

m∠X = _____

7

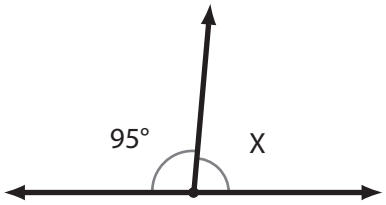

m∠X = _____

© 2013 Math Plus Motion, LLC

math Antics Worksheets

Name: _____

Date: _____

Finding an Unknown Angle - Set 2

AAD 4

Instructions: For each set of complementary or supplementary angles, find the unknown angle (X).

1

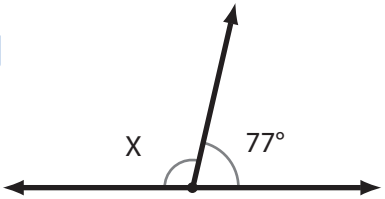

m∠X = _____

2

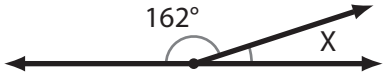

m∠X = _____

3

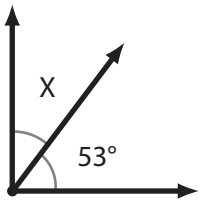

m∠X = _____

4

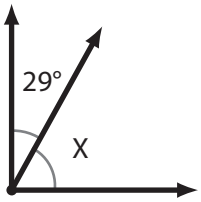

m∠X = _____

5

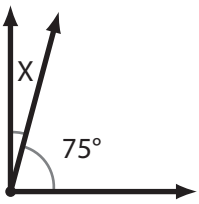

m∠X = _____

6

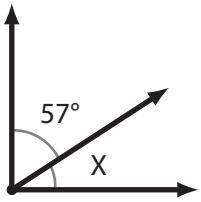

m∠X = _____

© 2013 Math Plus Motion, LLC

math Antics Worksheets

Name: _____

Date: _____

Finding an Unknown Angle - Set 3

AAD 5

Instructions: Find the unknown angle (A). These problems are a little more tricky, so if you have trouble, ask someone for help or check the answer key to see the solutions.

1

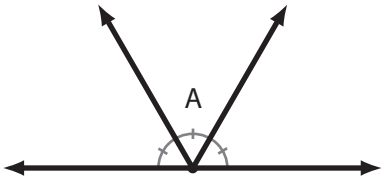

This supplementary angle is divided into three **equal** parts.

m∠A = _____

2

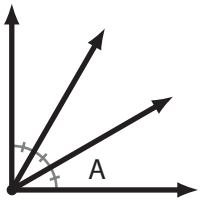

This complementary angle is divided into three **equal** parts.

m∠A = _____

3

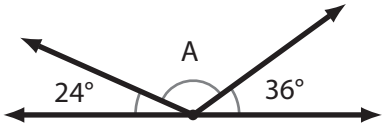

m∠A = _____

4

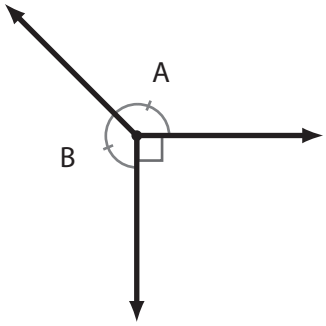

m∠A = m∠B

m∠A = _____

© 2013 Math Plus Motion, LLC