Counting objects (numbers 1-10)

Grade 1 Numbers & Counting Worksheet

Circle the correct number of objects.

Circle 7 drops. 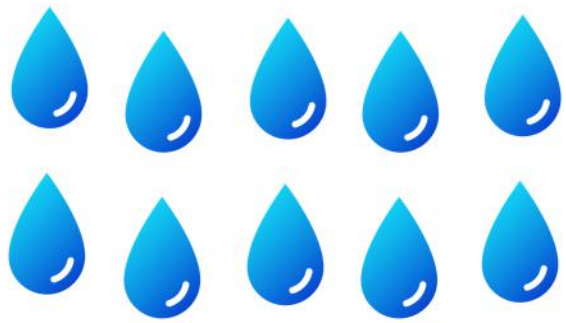	Circle 4 notes. 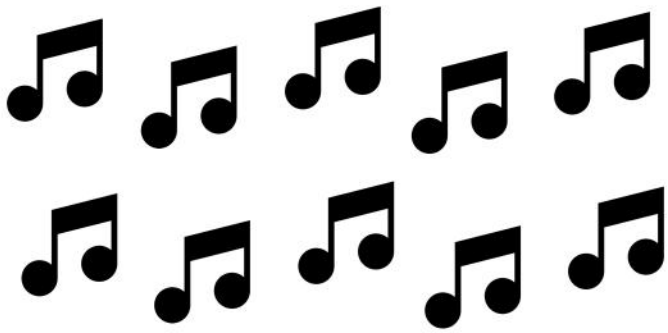
Circle 8 balls. 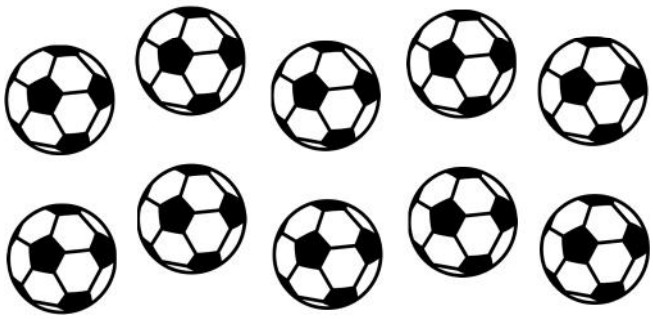	Circle 5 pencils. 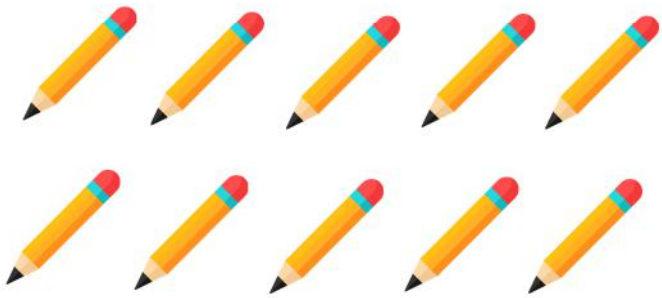
Circle 10 hearts. 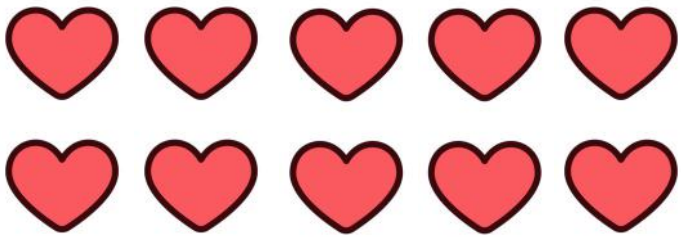	Circle 2 stars. 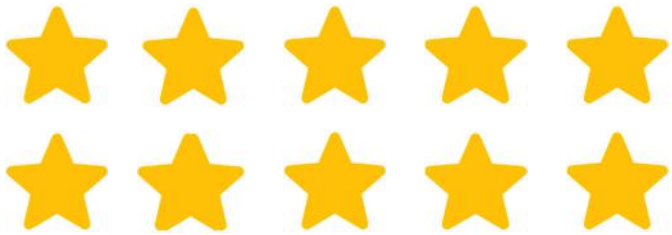

© www.k5learning.com