Name: _____

Counting by 2s

a.

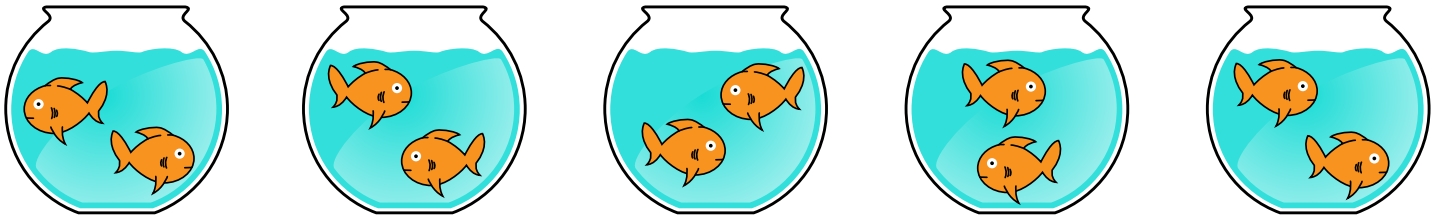

Find the total number of fish by counting by 2s.

2 4

_____ _____ _____ _____ _____

b.

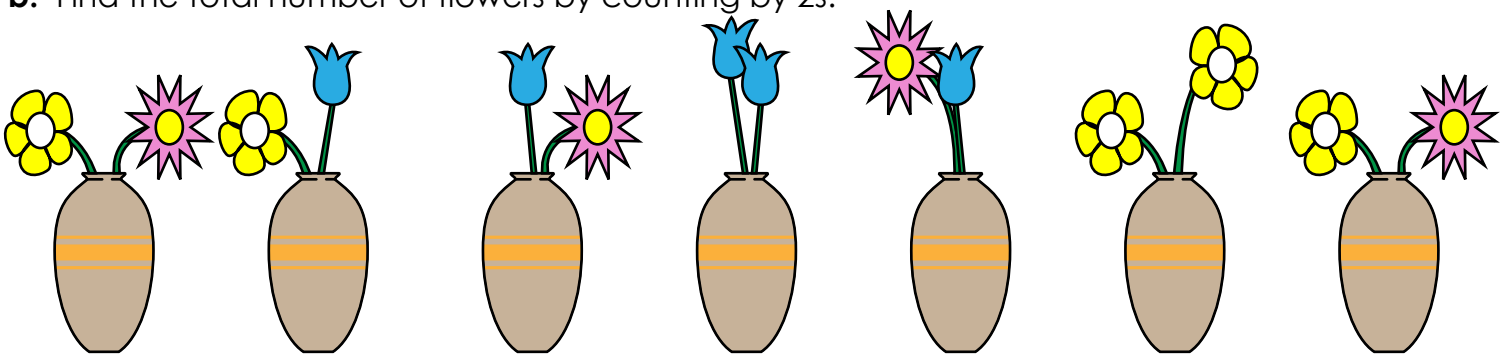

Find the total number of flowers by counting by 2s.

_____ _____ _____ _____ _____ _____ _____

c.

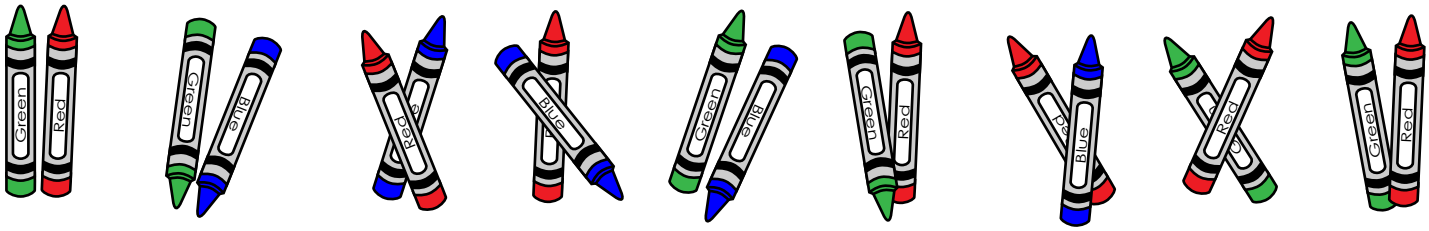

Find the total number of crayons by counting by 2s.

_____ _____ _____ _____ _____ _____ _____ _____ _____

d.

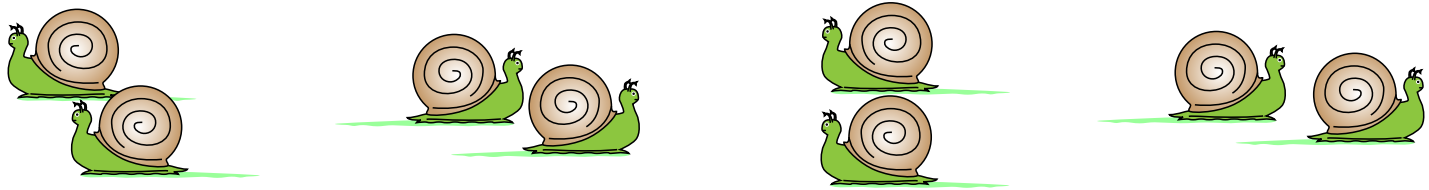

Find the total number of snails by counting by 2s.

_____ _____ _____ _____

ANSWER KEY

Counting by 2s

a.

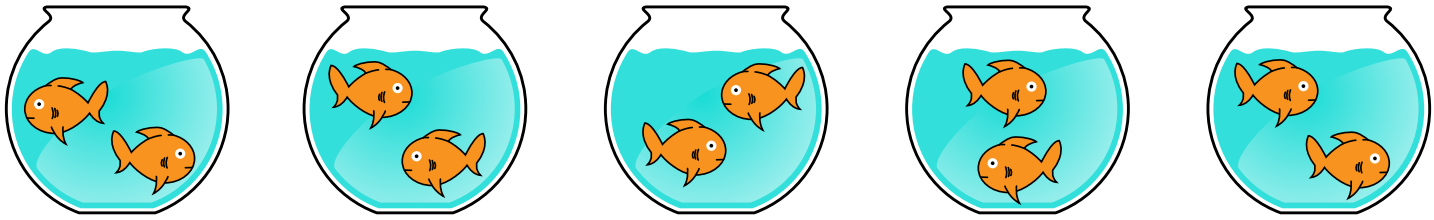

Find the total number of fish by counting by 2s.

2 4 6 8 10

b.

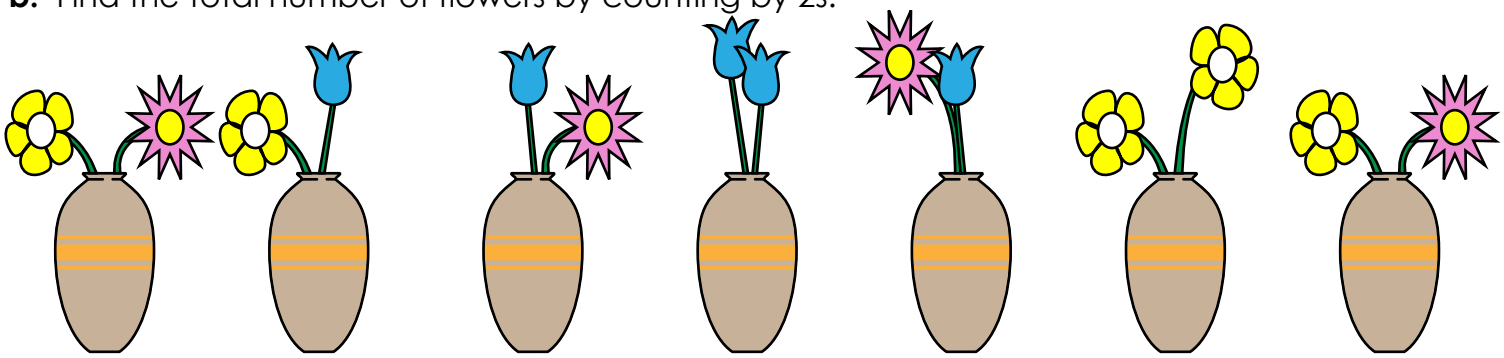

Find the total number of flowers by counting by 2s.

2 4 6 8 10 12 14

c.

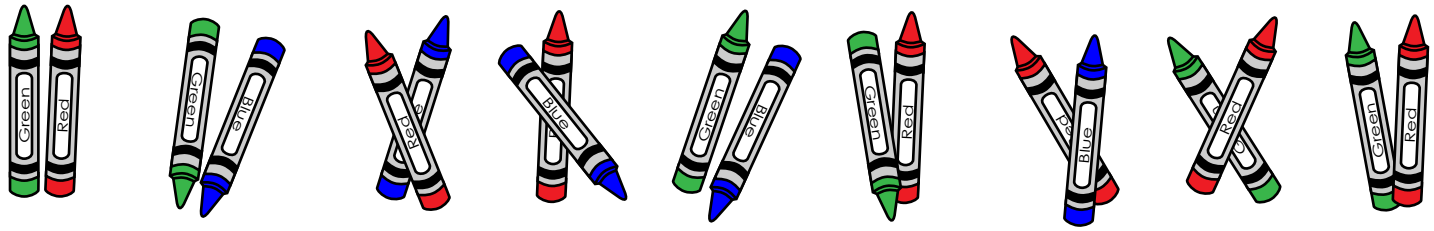

Find the total number of crayons by counting by 2s.

2 4 6 8 10 12 14 16 18

d.

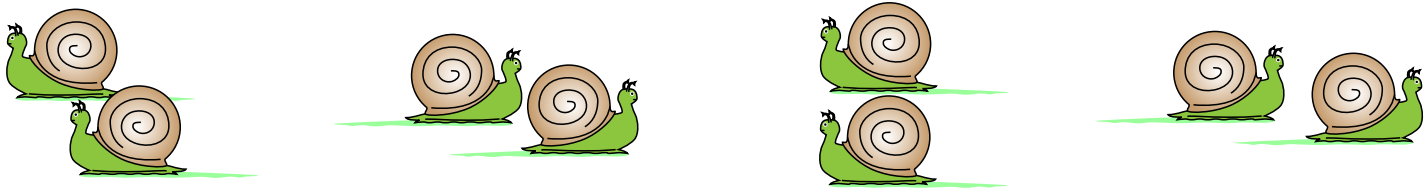

Find the total number of snails by counting by 2s.

2 4 6 8